ΦΥΛΛΑΔΙΟ ΜΑΘΗΜΑΤΙΚΩΝ

1. Κυκλώνω όσα αντικείμενα δείχνει ο αριθμός.

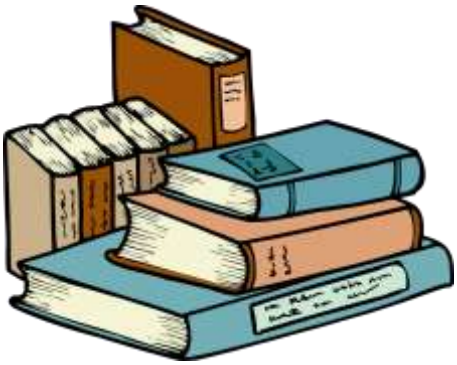

3

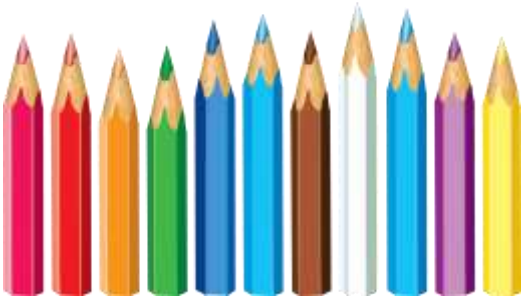

11

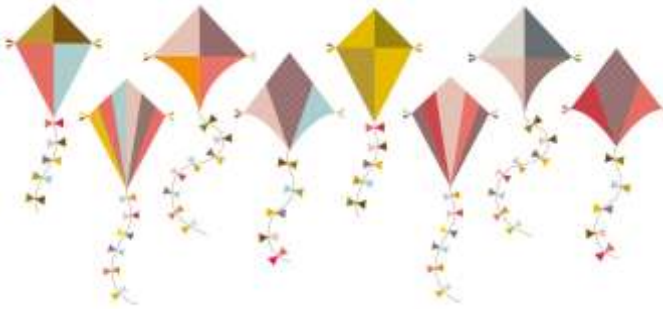

6

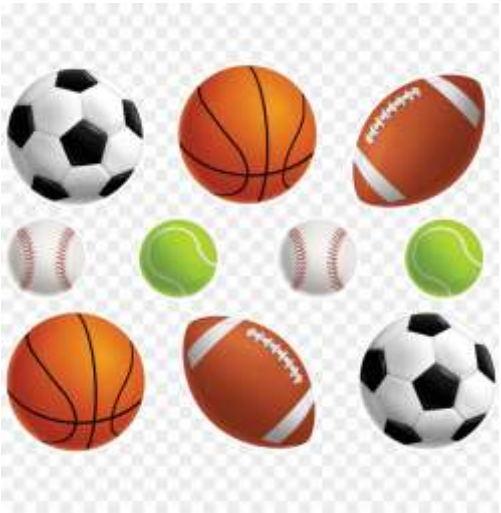

7

2.

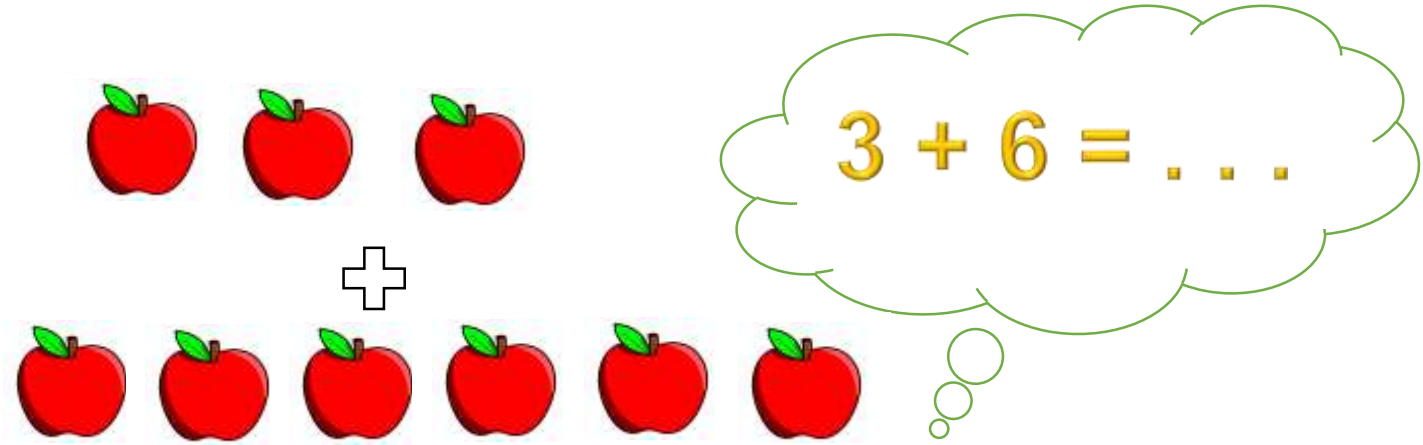

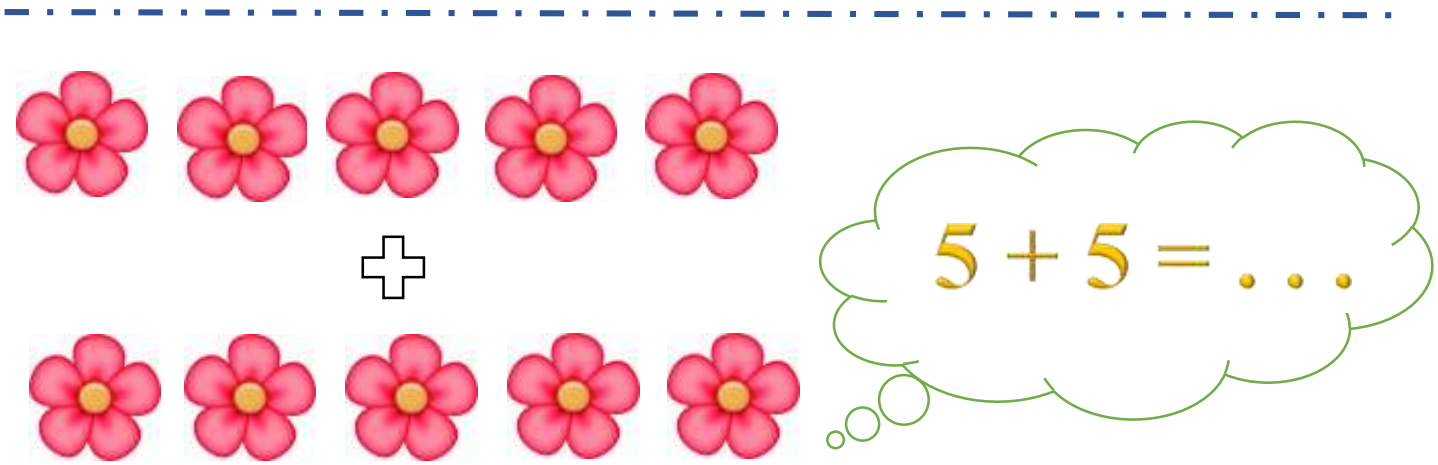

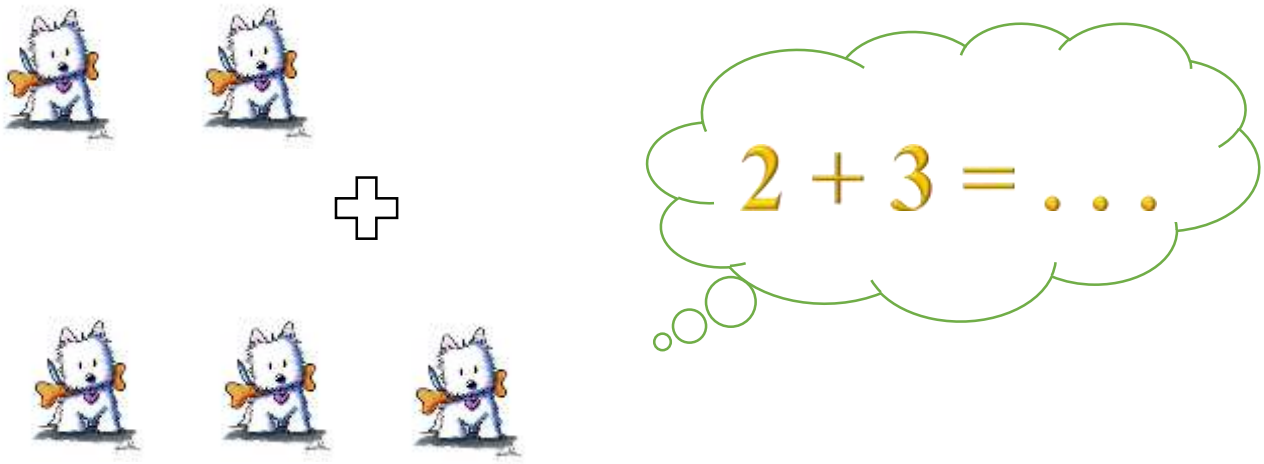

Κάνω τις προσθέσεις.